MSU Music Division

Sample Exam

MSU Theory Foundations Exam (150 points)

Name: _____

- This test can only be passed with a score of 90% or better. (135/150)
- Successful passage is required for entry into the Theory program at Minot State, beginning in each Spring semester. This pre-requisite applies to all music majors, minors, concentrations, participants, and those taking it as an elective.
- The test will be given during week two, again in October, and as the Final Exam.

I. Manuscript: Terms and Symbols (1 point each)

quarter rest quarter note half rest whole note

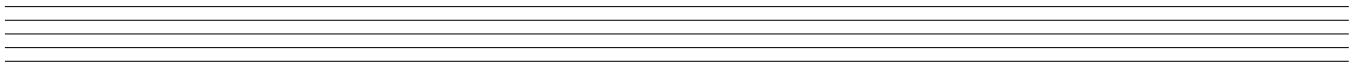

eighth rest thirty-second note dotted eighth note half note

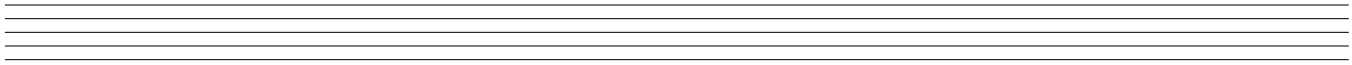

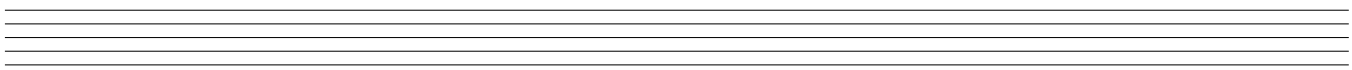

Draw the four standard clefs, name them, and place a notehead on Middle C

a_____ b_____ c_____ d_____

1. Name the lines used to extend the staff up or down. _____

2. On which side of the stem do flags always appear? _____

3. What is the name for the lines which group smaller note values together into a beat? (For example, four sixteenths beamed together.) _____

4. Which line does a half-rest touch? _____ a whole? _____

II. Intervals (1 point each)

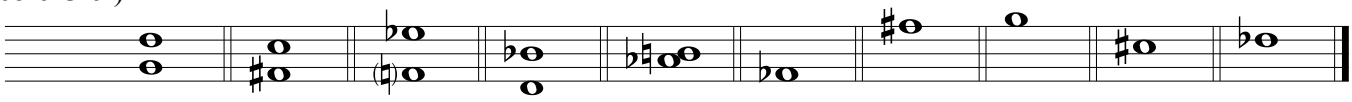

Notate or identify the following

(Treble Clef)

_____ _____ _____ _____ _____ P5 ↑ M6 ↓ A4 ↓ m3 ↑ P4 ↓

© 2016 Minot State University

III. Key Signatures and Scales (1 pt each)

1. Identify the following **pairs** of keys: Major, minor.

4 b: _____, _____ 6 b: _____, _____ 2 b: _____, _____ 1 #: _____, _____

7 #: _____, _____ 4 #: _____, _____ 7 b: _____, _____ 3 b: _____, _____

2. What is the name for major/minor keys with the same signature? _____

3. What is the name for major/minor keys from the same pitch? _____

4. What is the order of sharps? _____ flats? _____

5.

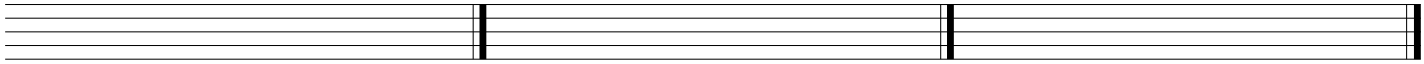

Write the key signature & a one 8ve scale; add any necessary accidentals (2 points each)

D major, ascending c minor, descending g# har minor, desc.

(Treble Clef)

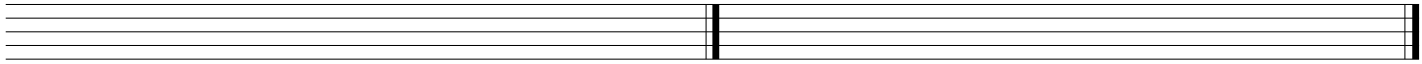

f# melodic minor, asc. melodic minor, descending

(Bass Clef)

6. Give the name for each of the following scale degrees. (4 would be sub-dominant, for example)

1 _____ 5 _____

6 _____ 2 _____

7 (as found in major) _____

IV. Triads and 7th Chords

Write the following chords in root position (1 pt each)

d min C7 Eb maj g min 7 f# min Db maj

(Treble Clef)

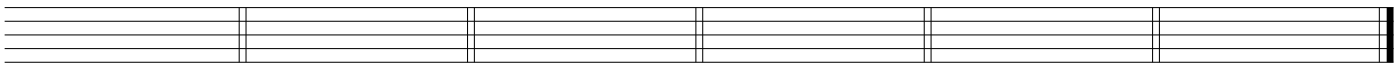

B7 (Bass Clef) | f min7 | F maj7 | c# min | g# dim | A+ (aug)

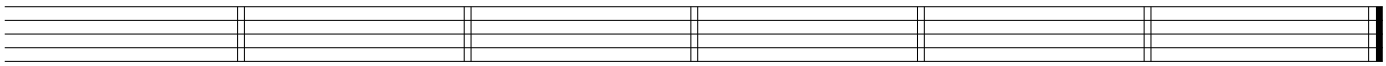

1. What is the figure used to indicate a triad in first inversion? _____

2. What is the figure used to indicate a 7th chord in third inversion? _____

3. What is the root of a chord whose bass is C and figure is 6/4? _____

4. What is the root of a chord whose bass is F and figure is 4/3? _____

5. What bass pitch should be played for a G7/D chord? _____

V. Meter and Metric Transposition

1. How many quarter notes = a dotted half note? _____

2. How many eighth notes = a whole note? _____

3. How many 64th notes = a 16th note? _____

4. How many flags are on a 64th note? _____

5. What kind of meter divides beats into two equal parts? _____

6. What kind of meter divides beats into three equal parts? _____

7. For the following meters, name the unit-of-the-beat and **two** relative meters.

Given	Unit-of-the-beat (1 pt)	Relative meters (1 pt)
3/4		
6/8		

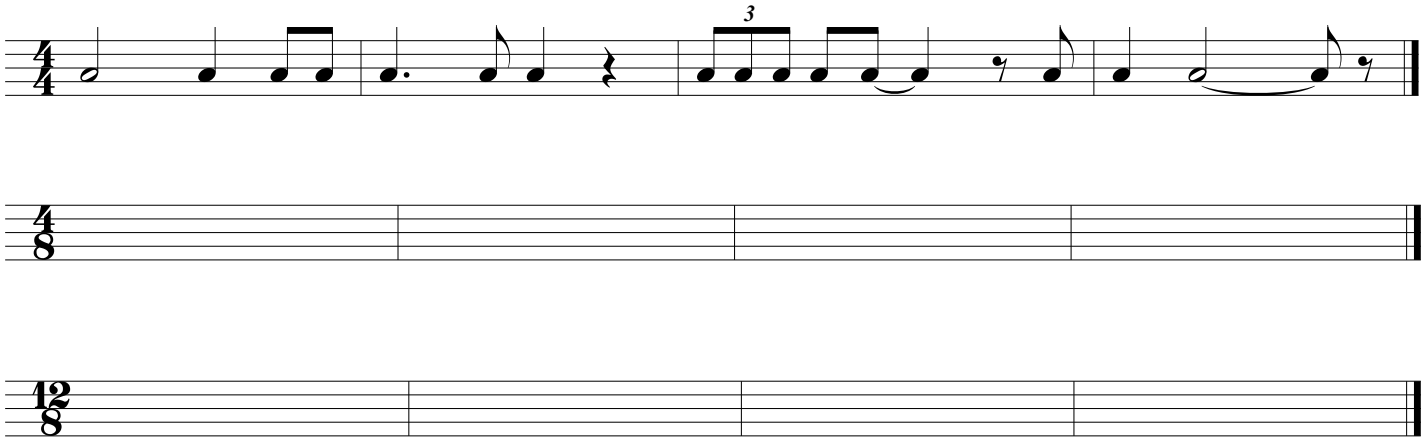

Copy the given rhythm in the following meters (4 pts each)

VI. Analysis

Give the Roman numeral symbol for each root-position triad found in the following scales (1 pt. each)

Major: _____, _____, _____, _____, _____, _____, & _____

Harmonic minor: _____, _____, _____, _____, _____, _____, & _____

1. A standard Authentic cadence uses which two chords? _____

2. A cadence which moves from dominant to anything other than tonic is called a _____ cadence.

3. The "amen" cadence, or subdominant to tonic, is called a _____ cadence.

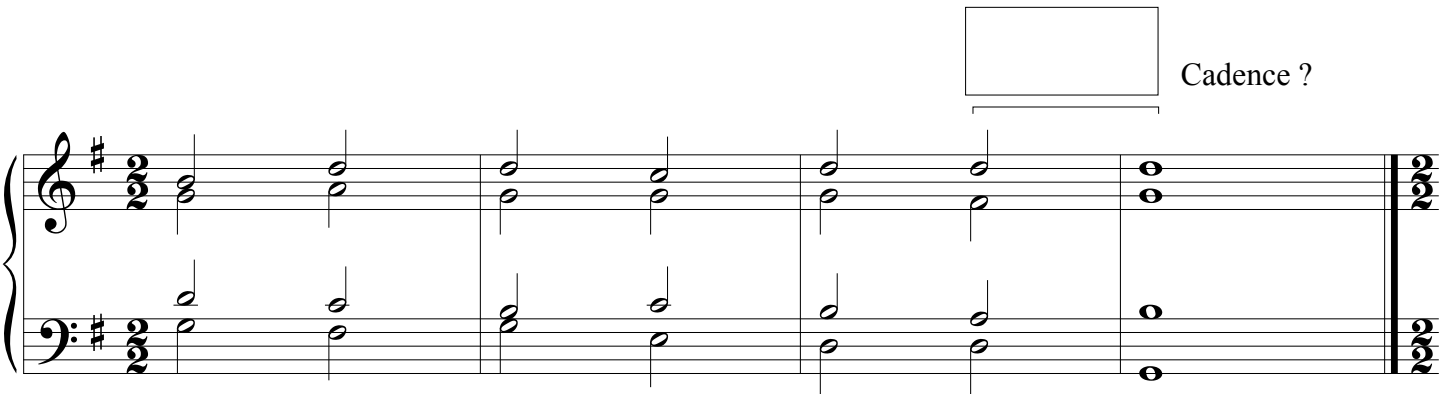

Analyze the given chorale, indicating chord quality, inversion, and cadence type (8 pts)

_____ _____ _____ _____ _____ _____ _____

VII. Figured Bass

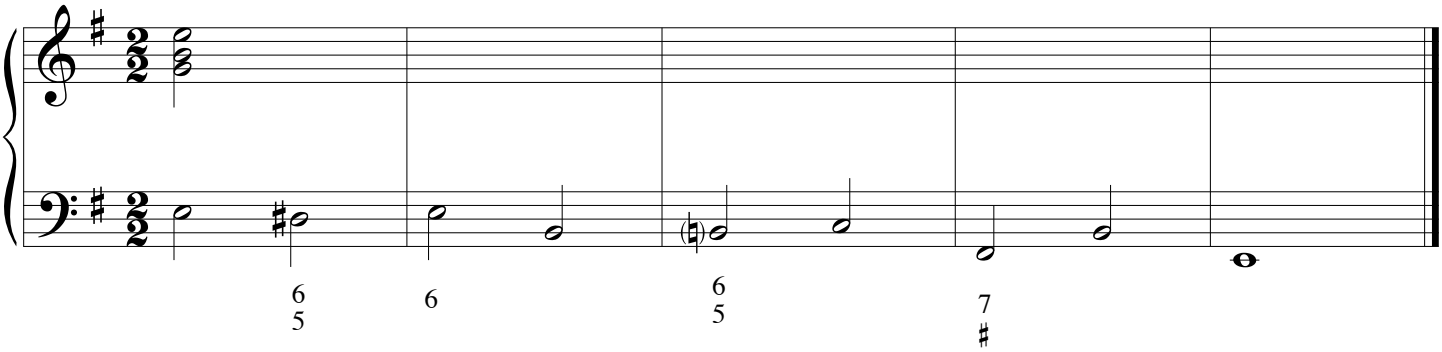

Complete the following treble part in keyboard style, from the given bass line and figures. Use the smoothest possible voice-leading in the right hand, in close position, and form a complementary shape to the bass line where possible. (10 pts.)

VIII. SATB part-writing

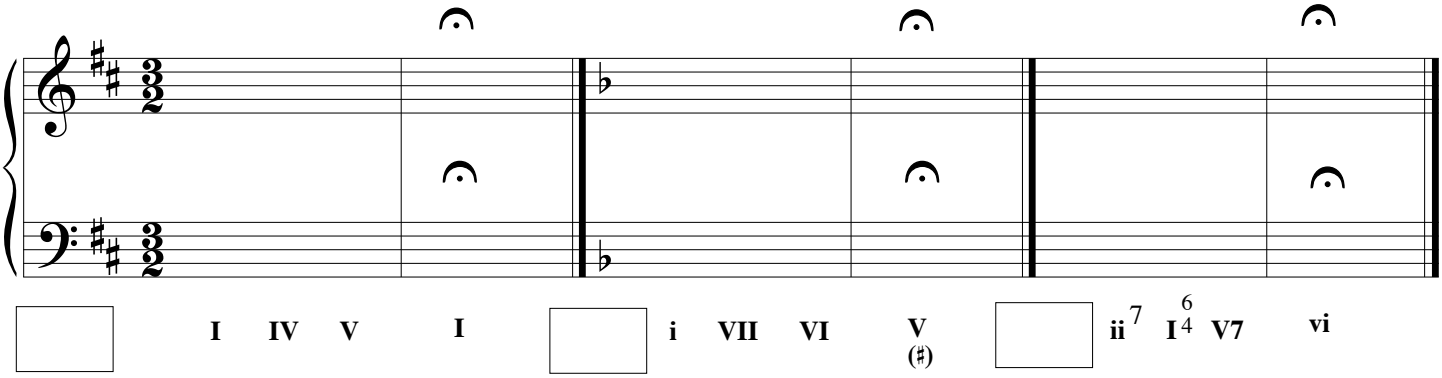

Complete the following cadences in SATB style, following strict guidelines for voice-leading and range. Identify the type of cadence above the given bracket. (5 pts. each)